Matériel 8 – Le poids des animaux

Quels animaux voyez-vous ? Ajoutez les poids qui manquent. Puis classez les animaux selon leur masse. Lequel est le plus léger et lequel le plus lourd ?

80 g 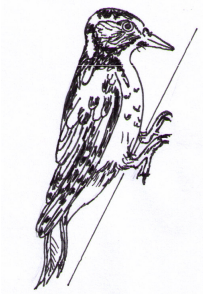	500-800 kg 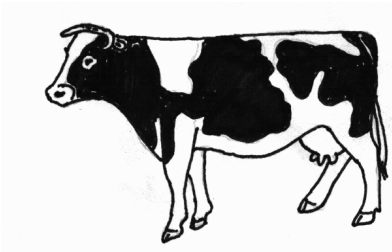	120-200 mg 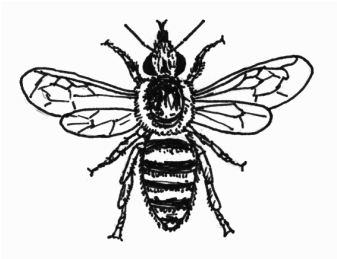
120 000 g 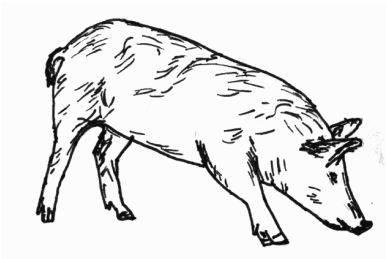	_____ 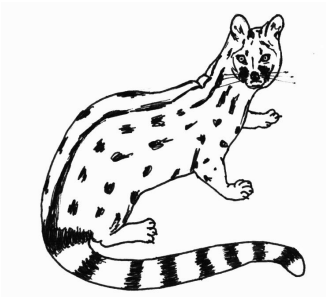	200-300 kg 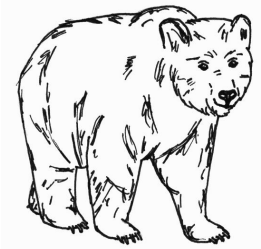
500 g 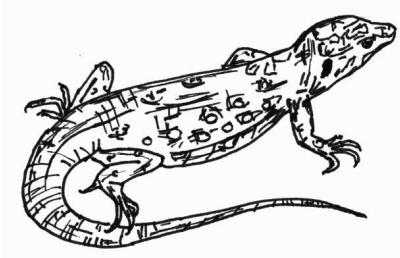	30 g 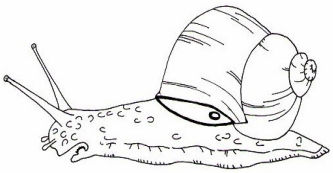	_____ 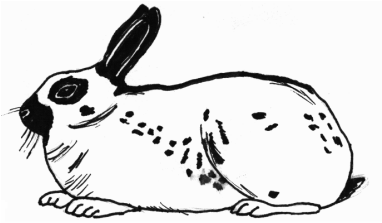